Name _____ Date _____

Extension
Lesson 6

Identifying and Completing Patterns

What is missing in each row?

1.

	× × ×		× × × × × × ×	
1	3	5		9

2.

	• • • •		• • • • • • • •	
2		6		10

3.

				× × × × × × × × × × ×
3		7		11

4.

4		8		12

© Education Development Center, Inc.