Name _____ Date _____

Extension
Lesson 1

Finding the Amount Left

How much is left?

1. 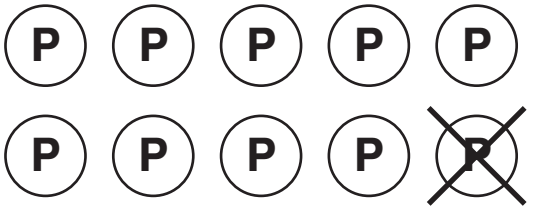

9 ¢

2. 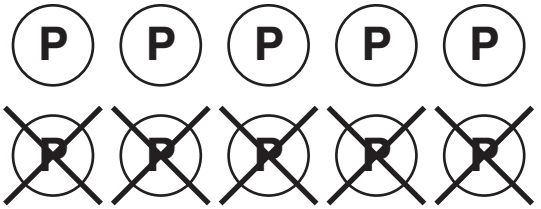

_____ ¢

3. 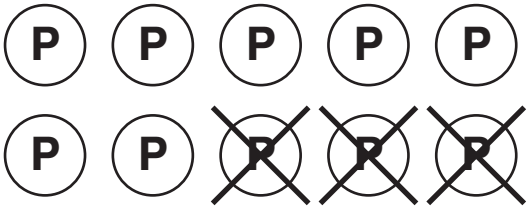

_____ ¢

4. 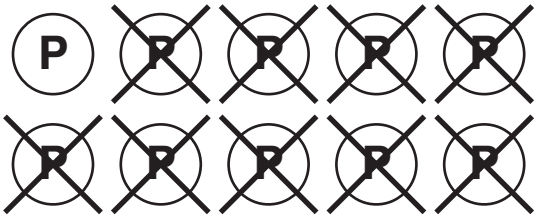

_____ ¢

5. 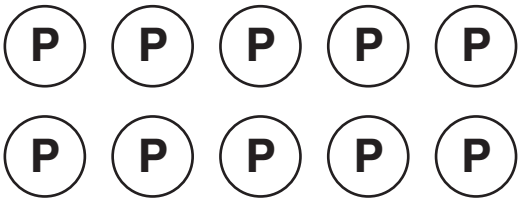

_____ ¢

6. 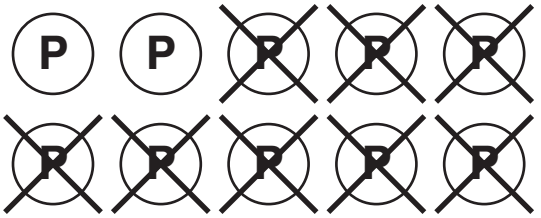

_____ ¢

7. 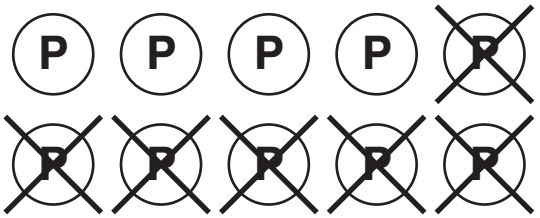

_____ ¢

8. 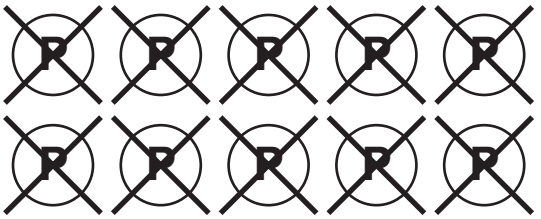

_____ ¢

© Education Development Center, Inc.