Name _____ Date _____

Extension
Lesson 1

Ten and Some More

Which number is 1 more

1. 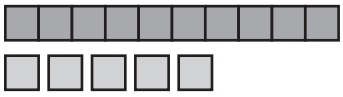
2. 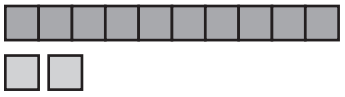
3. 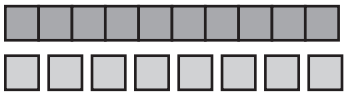
4. 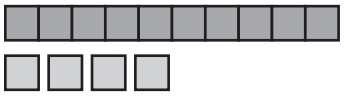
5. 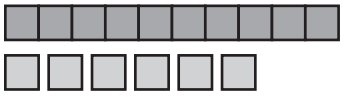

19

15

16

13

17

Which number is 1 less?

6. 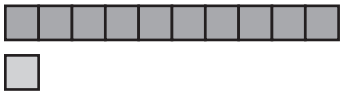
7. 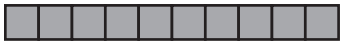
8. 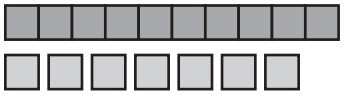
9. 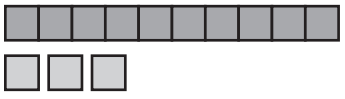
10. 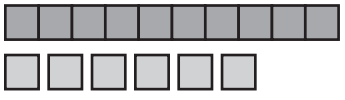

16

10

15

12

9

© Education Development Center, Inc.