Name _____ Date _____

Extension
Lesson 2

Lots of Tens and Some More

Write the number that is 1 more.

1. 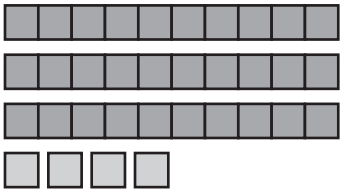

35

2. 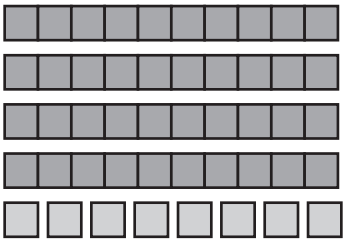

_____

3. 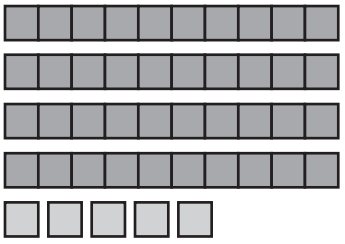

_____

4. 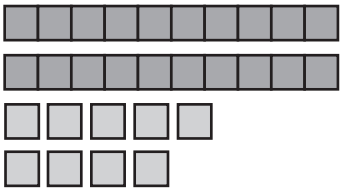

_____

Write the number that is 10 more.

5. 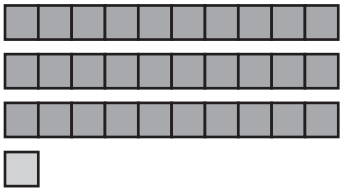

_____

6. 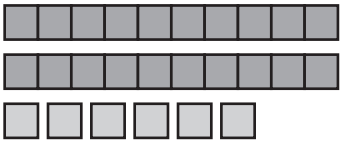

_____

Write the number that is 10 less.

7. 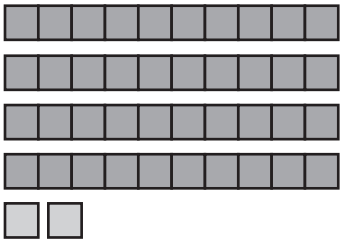

_____

8. 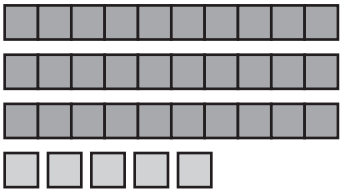

_____

© Education Development Center, Inc.