Name _____ Date _____

Extension
Lesson 3

Using Dimes and Pennies

D is for dime, worth 10¢.

P is for penny, worth 1¢.

How many coins are there? What is the value?

1.

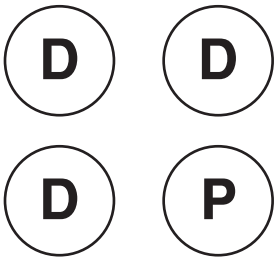

4 coins

_____ ¢

2.

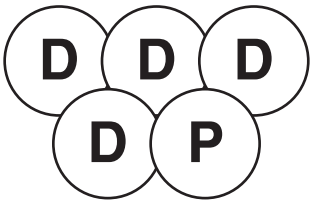

_____ coins

_____ ¢

3.

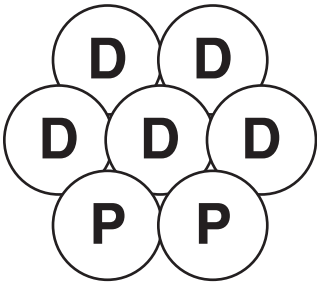

_____ coins

_____ ¢

Label the coins to show each amount.

4.

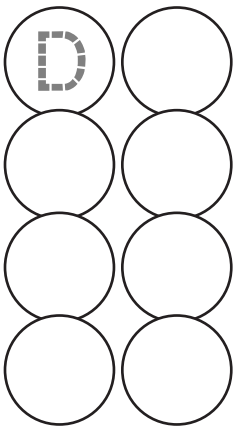

8 coins
35¢

5.

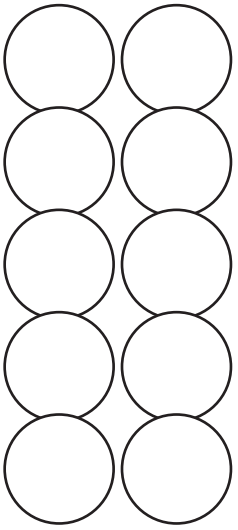

10 coins
46¢

6.

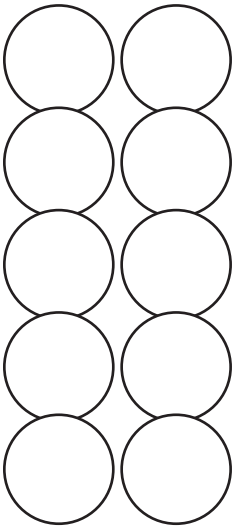

10 coins
91¢

© Education Development Center, Inc.