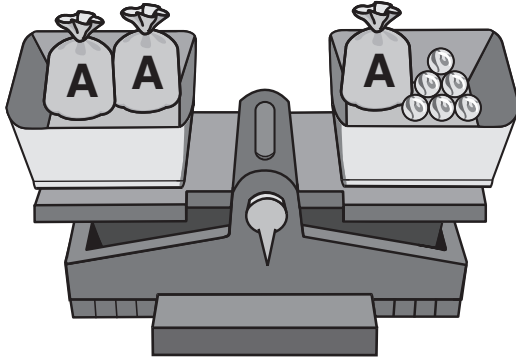


# Finding Missing Weights

Write the missing number.

1.




Bags with the same letter have the same number of marbles in them.



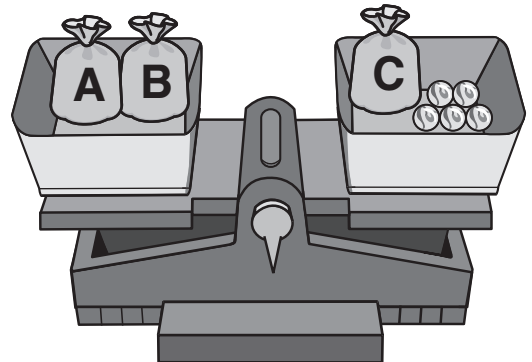
 has 6 marbles.

2.



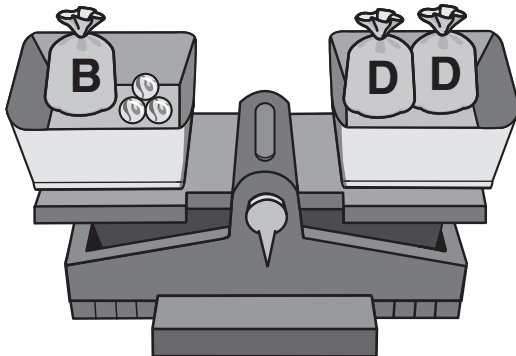
 has \_\_\_\_\_ marbles.

3.



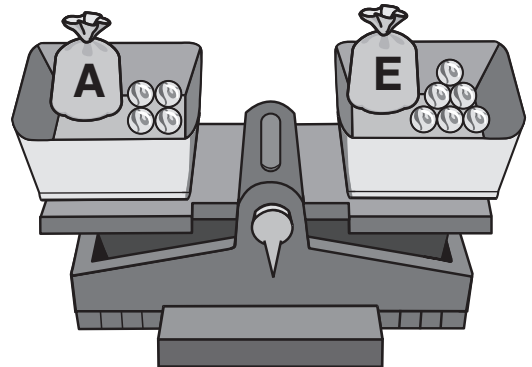
 has \_\_\_\_\_ marbles.

4.



 has \_\_\_\_\_ marbles.

5.



 has \_\_\_\_\_ marbles.