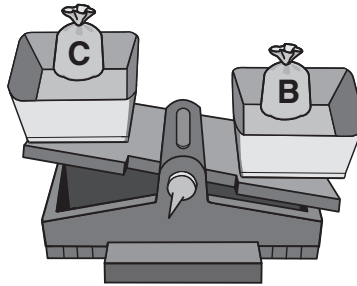
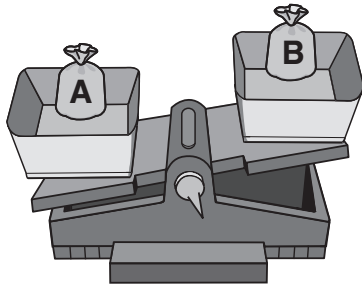


Comparing Weights


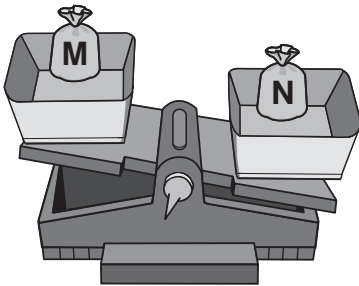
Look at the balances.



1. Circle the heaviest.





2. Circle the lightest.



3. Circle the heaviest.



4. Circle the lightest.



5. Circle the heaviest.



6. Circle the lightest.

