Chapter 7
Lesson 6

Name _____ Date _____

Modeling Numbers to 99

NCTM Standards 1, 2, 6, 7, 8, 9, 10

1. Draw a line to match.

Room Number	Blocks
45	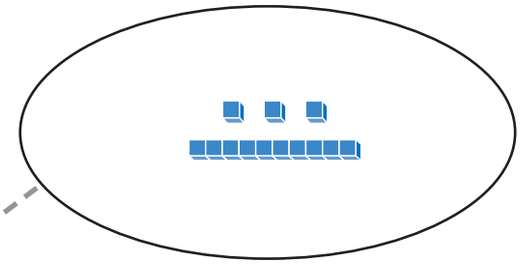
13	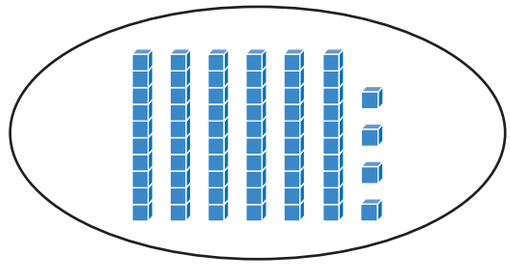
52	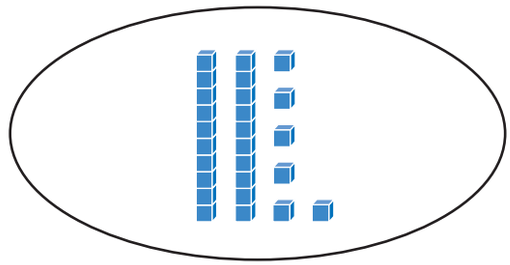
26	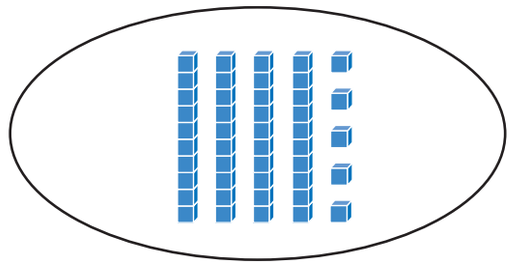
64	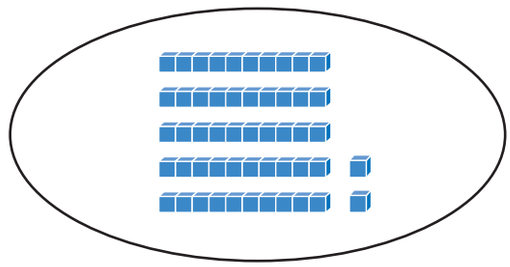

© Education Development Center, Inc.

NOTE: Your child is learning to recognize the base-ten block representations of numbers. Ask your child what the rods and units show.

What is the number?

2.

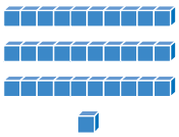

room 31

3.

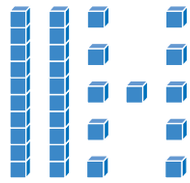

room

4.

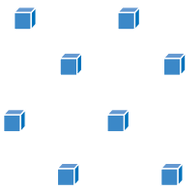

room

5.

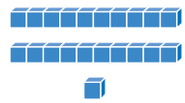

room

6.

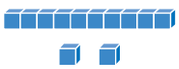

room

7.

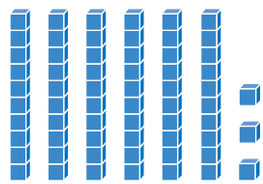

room

8.

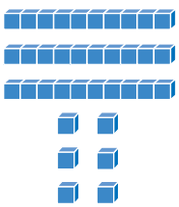

room

9.

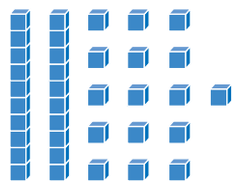

room

Problem Solving

10. Vi's room number has 6 rods and some units.
What could her room number be?

_____

© Education Development Center, Inc.