Chapter 8
Lesson 5

Name _____ Date _____

Wholes and Halves

NCTM Standards 1, 2, 6, 7, 8, 9, 10

1.

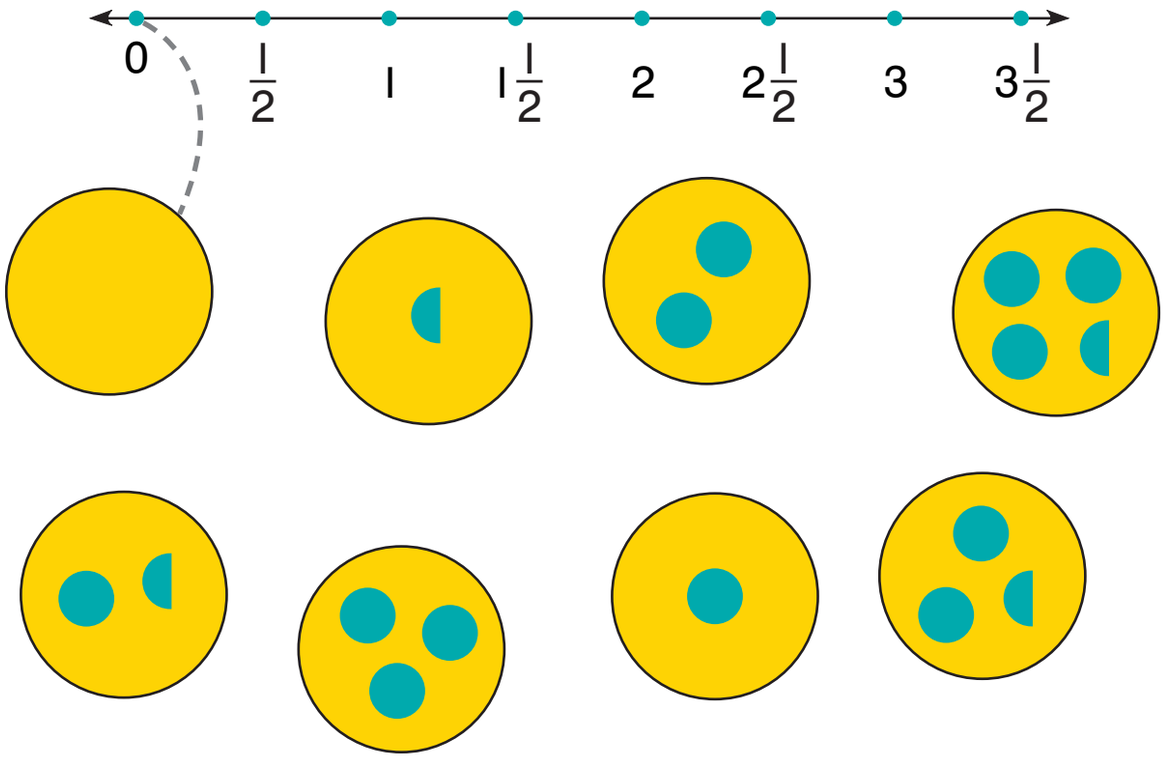

Match the pictures to the numbers.

How many circles are there?

2. 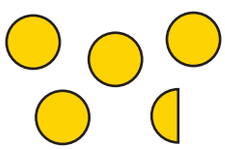

4 1/2

3. 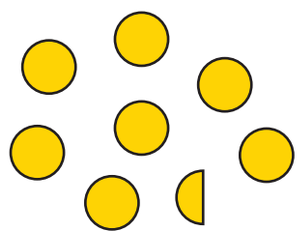

_____

4. 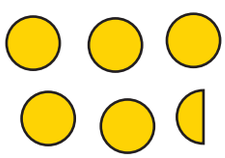

_____

5. 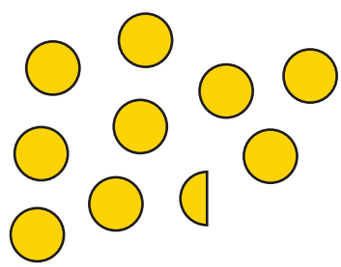

_____

© Education Development Center, Inc.

NOTE: Your child is beginning to identify quantities and write numbers that combine wholes and halves. Ask your child to tell you how many wholes and how many halves are in each picture on this page.

How many are there?

6. 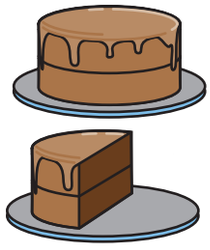

_____ 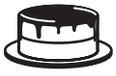

7. 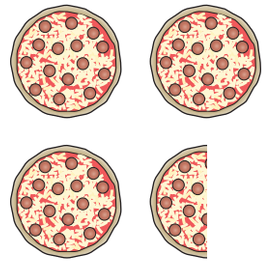

_____ 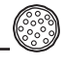

8. 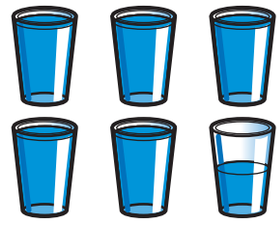

_____ 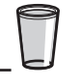

9. 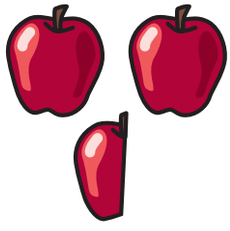

_____ 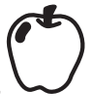

10. 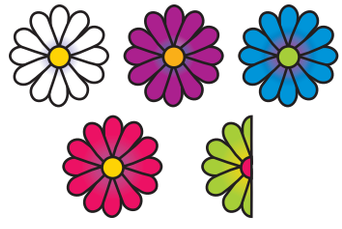

_____ 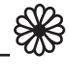

11. 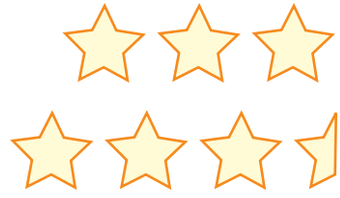

_____ 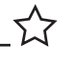

12. 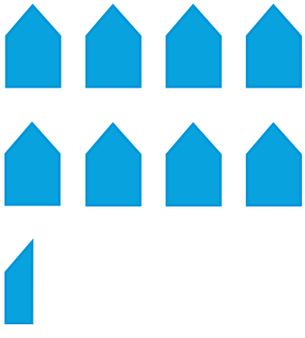

_____ 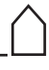

13. 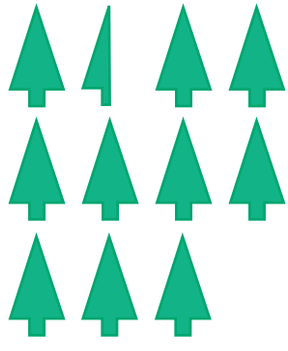

_____ 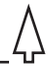

14. 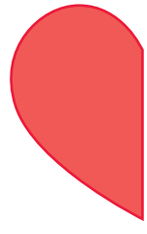

_____ 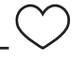

Challenge

15.

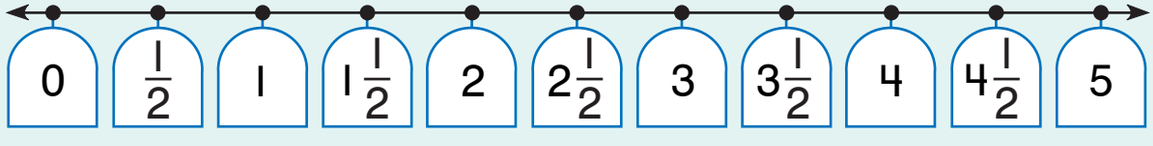

What number is halfway between 0 and 5?

© Education Development Center, Inc.