Name _____ Date _____

Chapter 10

# Review/Assessment

NCTM Standards 1, 3, 4, 6, 7, 8, 9, 10

## Write the missing numbers. Lessons 1, 2

**1.**

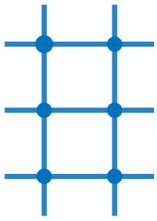

| | |
|---|---|
| — | 3 |
| \| | |
| + | |

**2.**

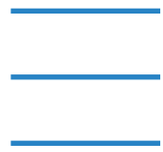

| | |
|---|---|
| — | |
| \| | |
| + | |

## Follow the directions to draw each path. Start at the dot. Lessons 3, 4

**3.**

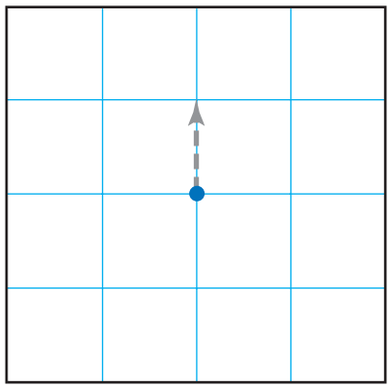

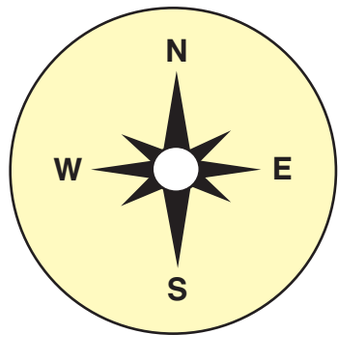

N E S S W N

**4.**

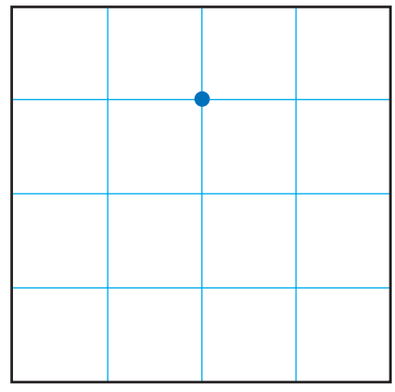

W S W S E

**5.** Start at the dot. Draw the mirror image. Record the directions. Lessons 5, 6

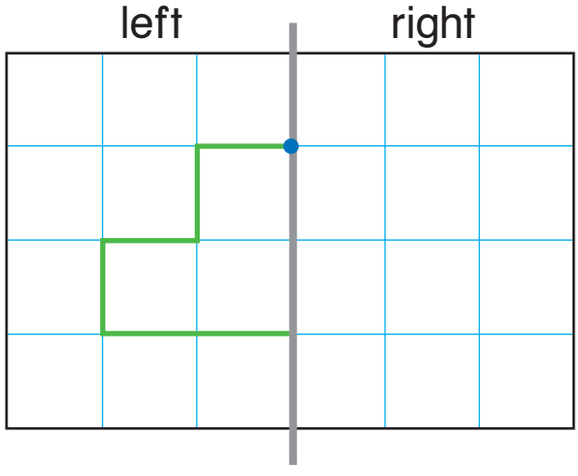


left side

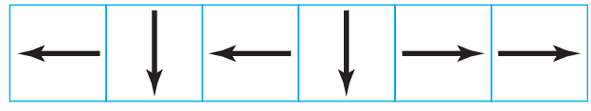

right side

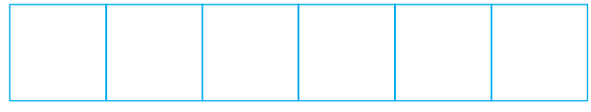

© Education Development Center, Inc.

**6.**

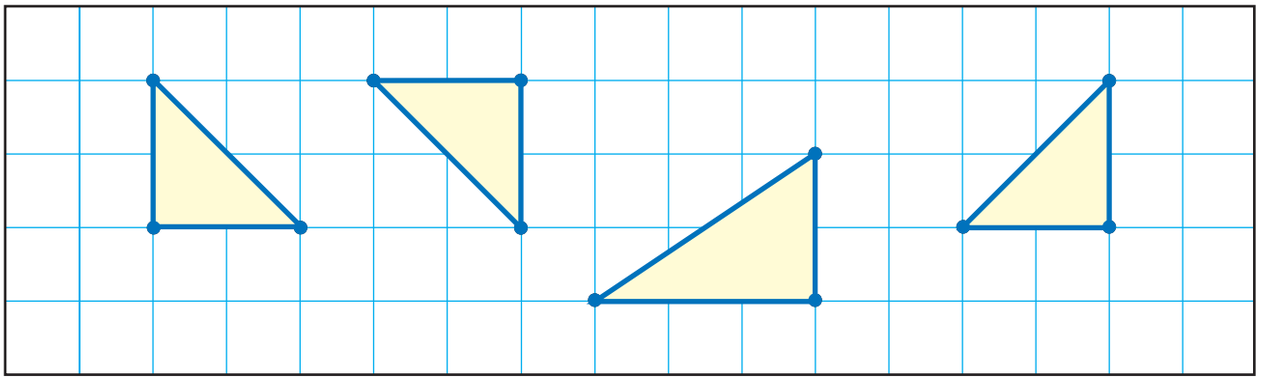

Circle the figure that does not have the same size and shape. Lesson 10

**7.** Match the figure to its name. Lesson 11

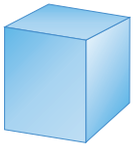

cylinder

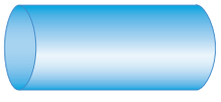

rectangle

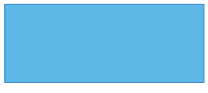

rectangular prism

## Problem Solving Lessons 8, 9, 12

**8.**

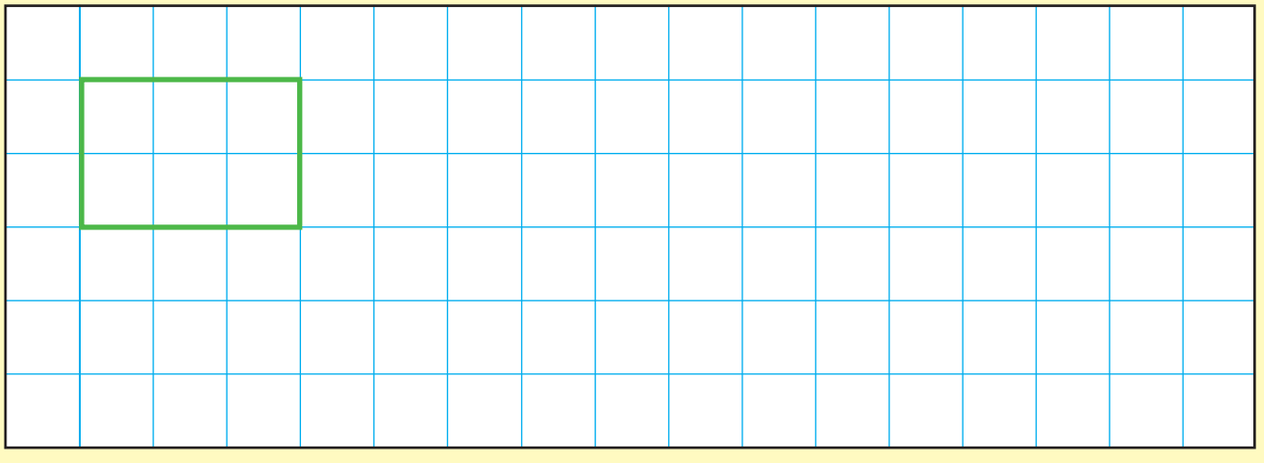

How many different rectangles cover 6 ☐?

_____ rectangles

© Education Development Center, Inc.