Name _____ Date _____

Practice
Lesson 2

Drawing Lines and Intersections

Draw dots to show where the lines intersect. Complete each table.

1.

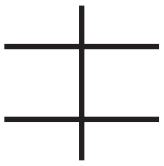

—	2
|	1
+	2

2.

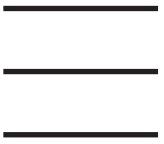

—	
|	0
+	

3.

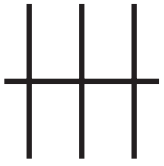

—	
|	
+	

4.

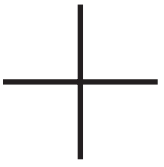

—	
|	
+	

5.

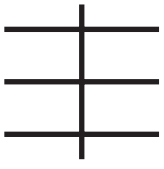

—	
|	
+	

6.

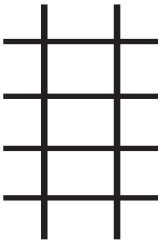

—	
|	
+	

© Education Development Center, Inc.