Name _____ Date _____

Practice
Lesson 4

Finding and Following Paths on a Grid

Start at the dot. Draw each path.

1.

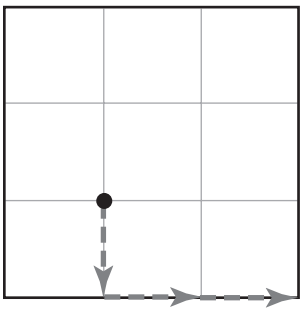

S E E

2.

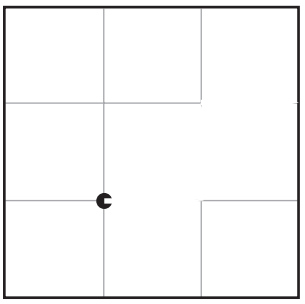

E N E

3.

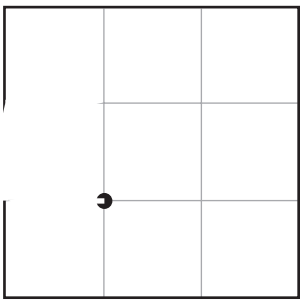

W N E

4.

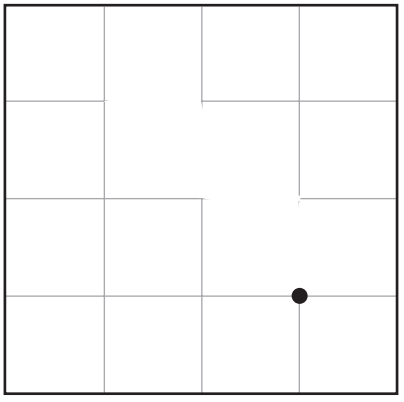

N W N W

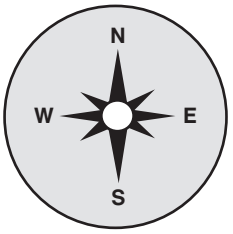

5.

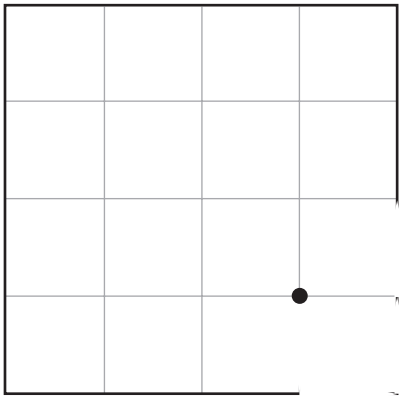

S E N N

6.

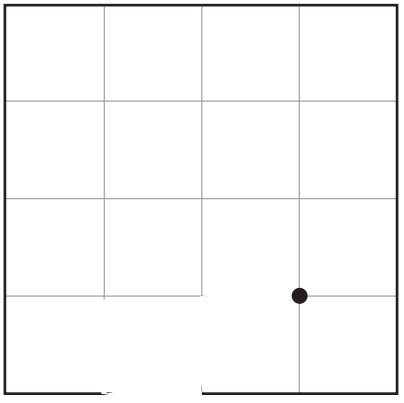

W S W N

7.

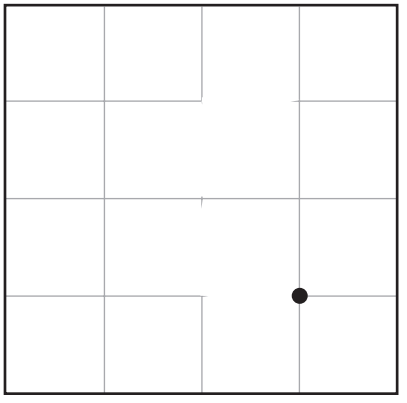

W N N E

© Education Development Center, Inc.