Name _____ Date _____

Spiral Review
Lesson 4

Number and Operations

Which is one more?

1.	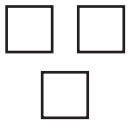	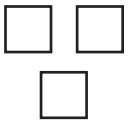	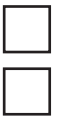	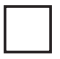	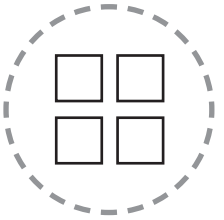
2.	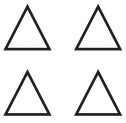	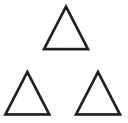	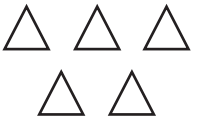	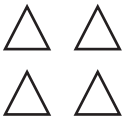	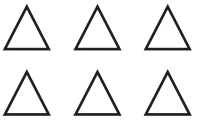
3.	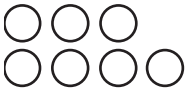	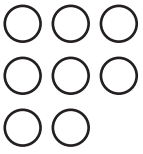	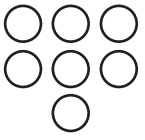	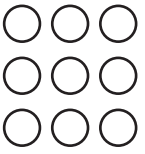	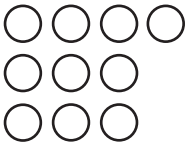
4.	5	6	7	8	9
5.	1	1	4	3	2
6.	8	9	8	7	10

© Education Development Center, Inc.