Name _____ Date _____

Spiral Review
Lesson 6

Measurement

Write the time.

1. 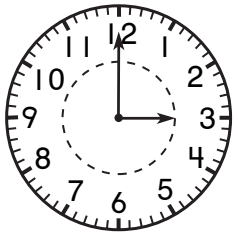

_____ : _____

2. 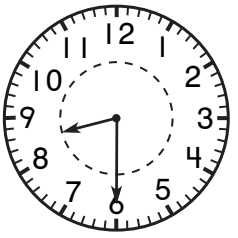

_____ : _____

3. 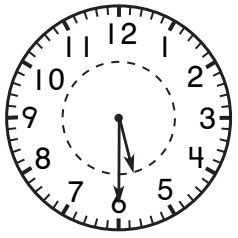

_____ : _____

4. 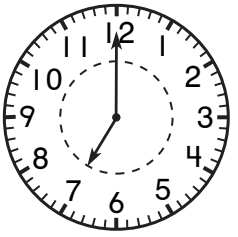

_____ : _____

Number and Operations

How many are there?

5. 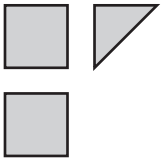

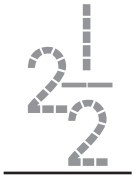

_____ 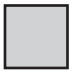

6. 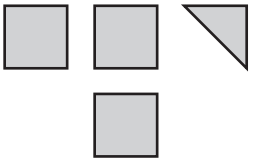

_____ 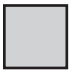

7. 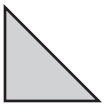

_____ 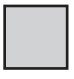

8. 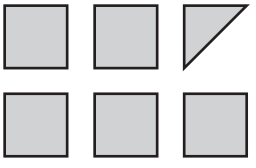

_____ 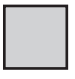

© Education Development Center, Inc.