Name _____ Date _____

Spiral Review
Lesson 6

Number and Operations

How many are there?

1.

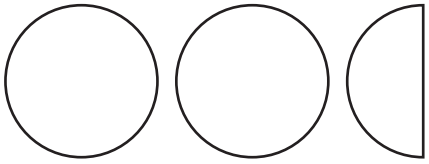

$2\frac{1}{2}$ _____ 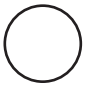

2.

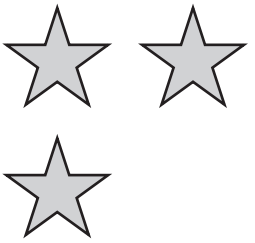

_____ 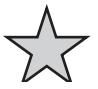

3.

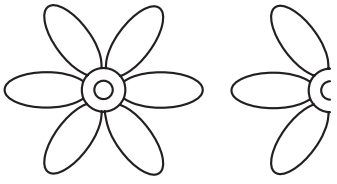

_____ 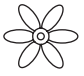

4.

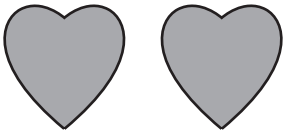

_____ 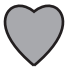

5.

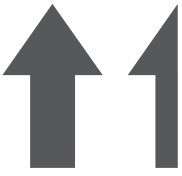

_____ 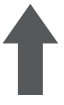

6.

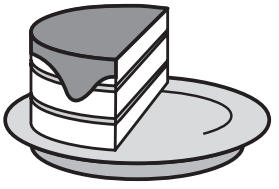

_____ 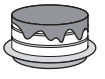

© Education Development Center, Inc.