Name _____ Date _____

Extension
Lesson 6

Patterns in Geometry

1

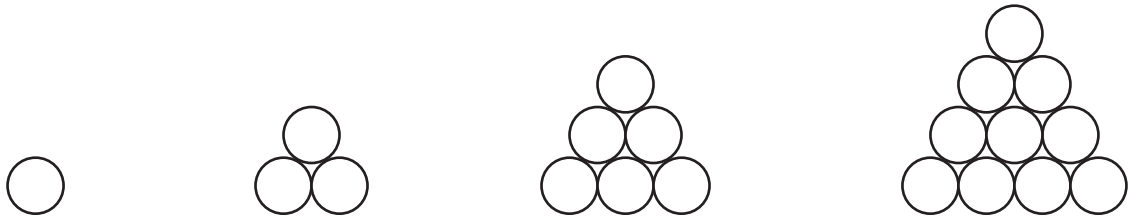

Describe the next figure following the pattern using words or pictures.

_____

_____

_____

_____

2

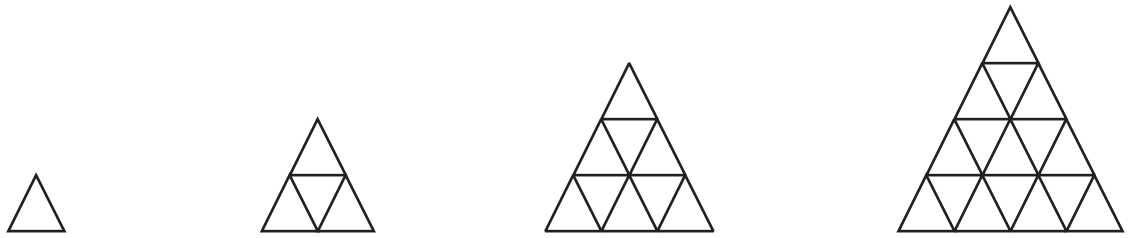

This figure is made up of 4 small triangles.

Three are like this: △ and one is like this: ▽.

How many small triangles (△ or ▽) are in the next figure following the pattern? How do you know?

_____

_____

_____

© Education Development Center, Inc.