Name _____ Date _____

Practice
Lesson 2

Connecting Multiplication and Division

Write the multiplication and division fact family for each picture.

1

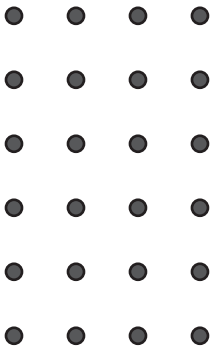

_____

_____

_____

_____

2

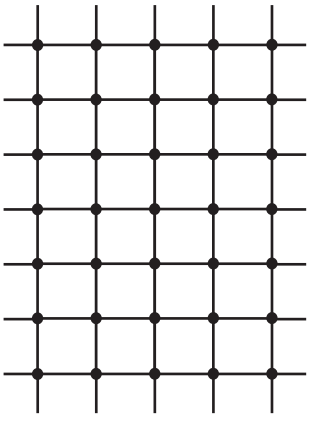

_____

_____

_____

_____

3

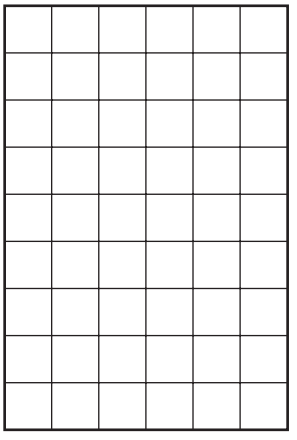

_____

_____

_____

_____

Test Prep

4 Lino finished half of his sandwich at lunch. For a snack, he ate half of what was left. He gave the rest of the sandwich to his brother. What fraction of the sandwich did Lino give his brother? Explain how you found your answer.

_____

_____

_____

_____

© Education Development Center, Inc.