Name _____ Date _____

Practice
Lesson 4

Combining Arrays

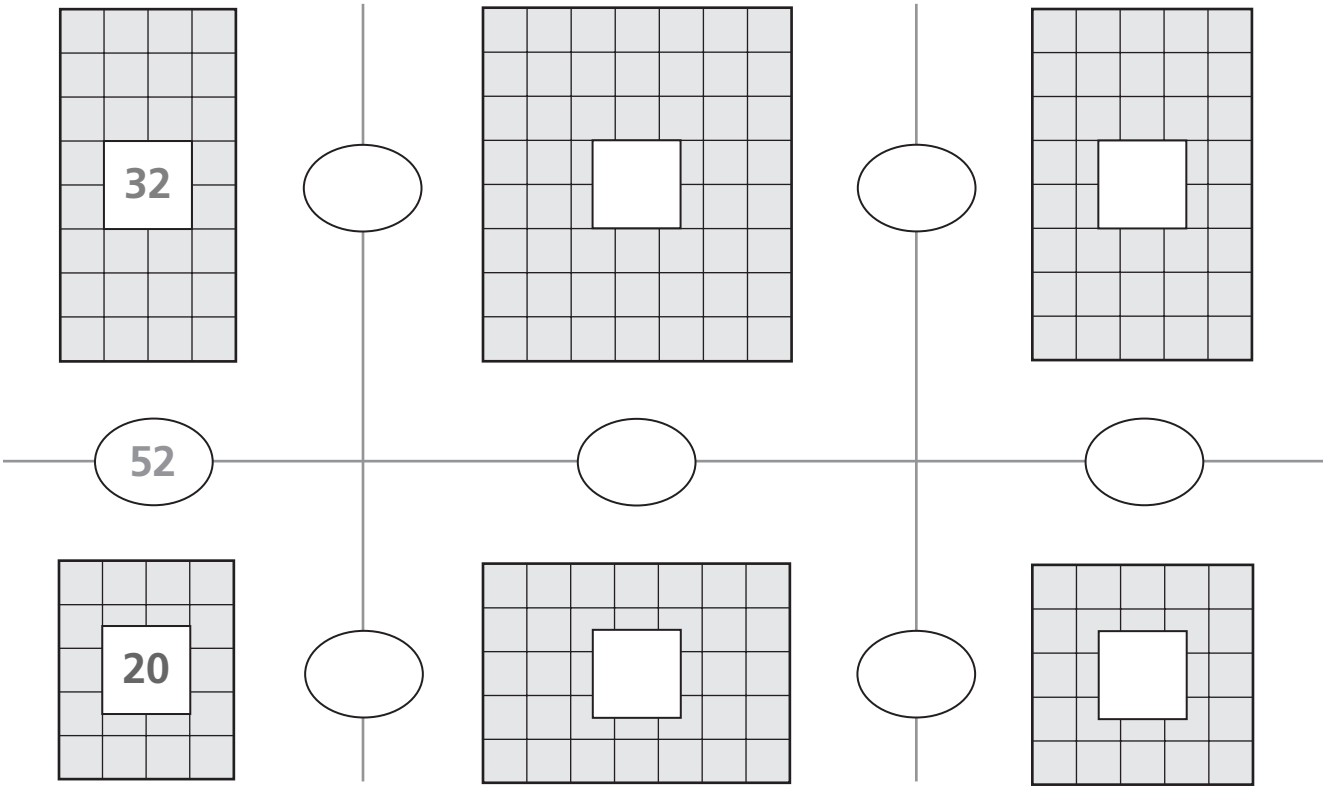

1 For each array, write the number of squares in the box. Each oval is between two arrays. Write the sum of the two arrays in the oval.

© Education Development Center, Inc.

Test Prep

2 What is the next number in the pattern? Explain the pattern.

0, 2, 6, 12, 20, ☐

_____

_____