Name _____ Date _____

Practice
Lesson 3

Identifying Congruent Figures

Circle the figure that is congruent to the figure on the left.

1 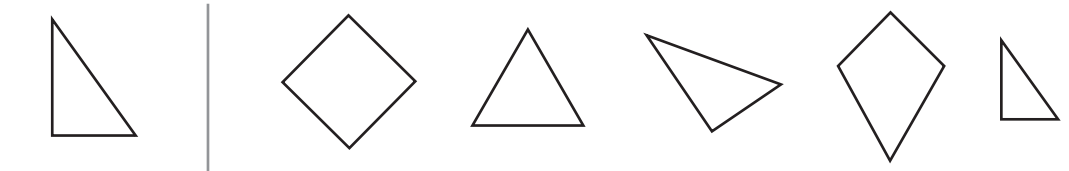

2 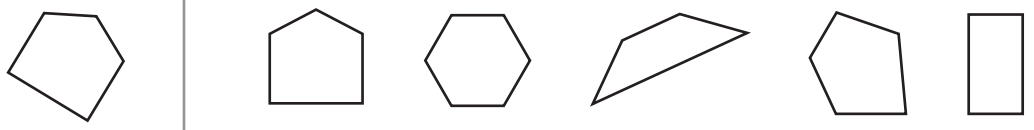

3 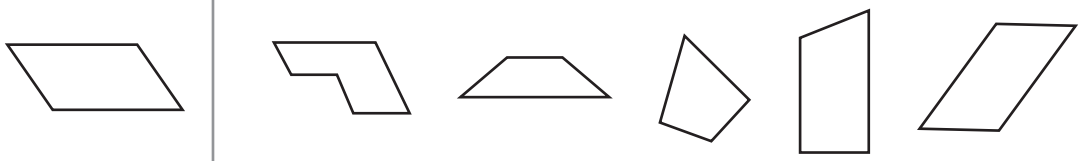

4 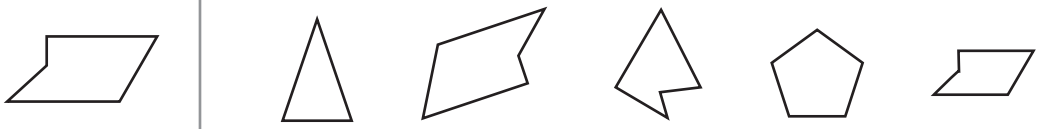

5 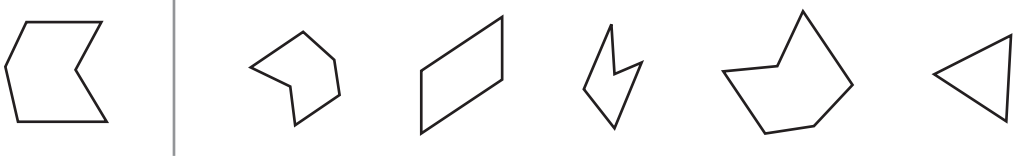

Test Prep

6 You toss a coin and a number cube labeled 1 to 6. You want to write a list of all possible outcomes. Explain how you can be sure your list includes all the possible outcomes.

_____

_____

_____

_____

© Education Development Center, Inc.