Name _____ Date _____

Spiral Review
Lesson 7

Number and Operations

Write a fraction to describe the shaded part.

1 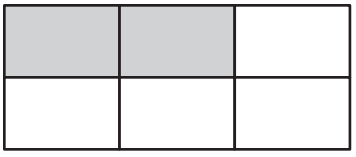

_____

2 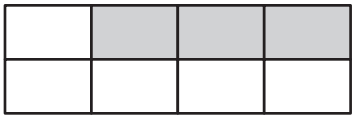

_____

3 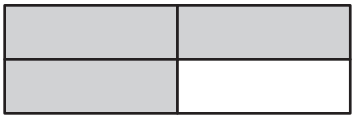

_____

4 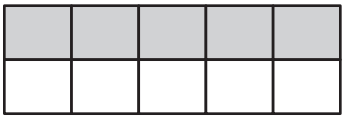

_____

5 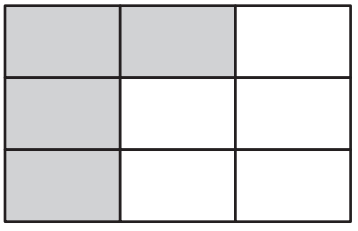

_____

6 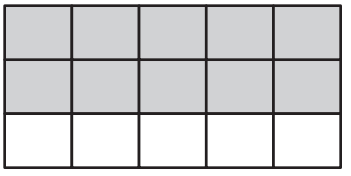

_____

Reasoning and Proof

The intersections are hidden by the card. Write the number of intersections.

7 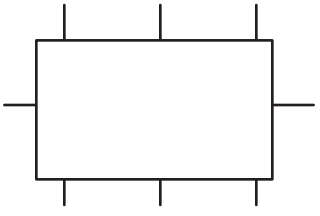

_____

8 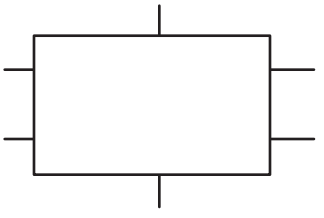

_____

9 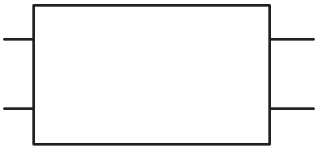

_____

10 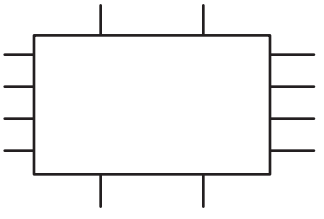

_____

© Education Development Center, Inc.