Name _____ Date _____

Spiral Review
Lesson 8

Number and Operations

Write a fraction for the shaded part of the whole.

1. 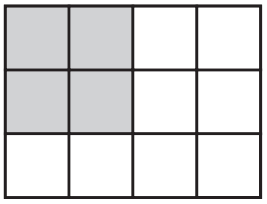

2. 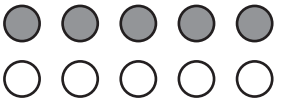

3. 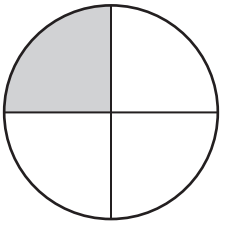

4. 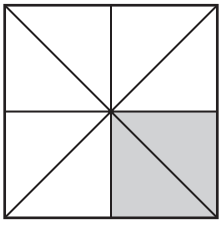

5. 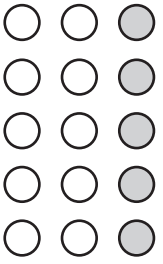

6. 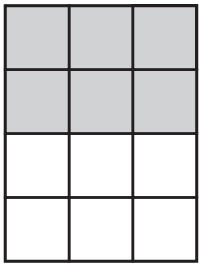

Algebra

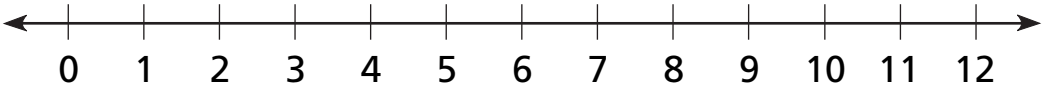

Fill in the missing number. You may use the number line to help you.

7. 8 + ☐ = 11

8. 12 − 7 = ☐

9. 10 − ☐ = 4

© Education Development Center, Inc.