Name _____ Date _____

Number and Operations

Find the fraction of an hour represented by the shaded section of the clock.

1. 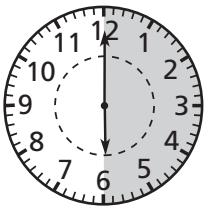

2. 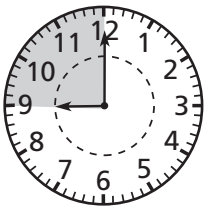

3. 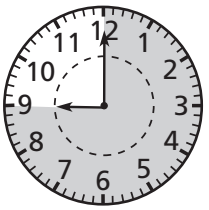

4. 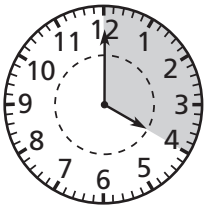

5. 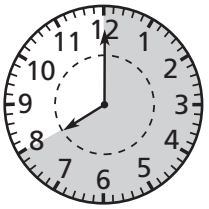

6. 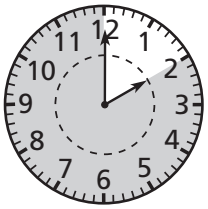

Measurement

Circle the container that has the greater capacity.

7. 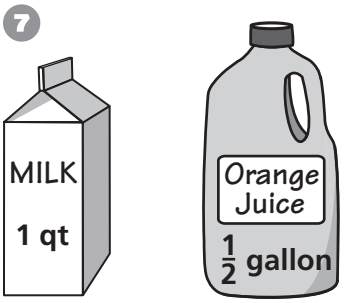

8. 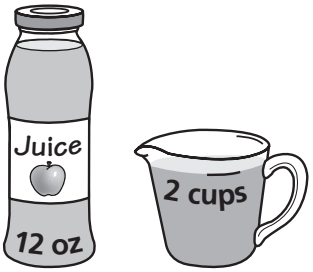

9. 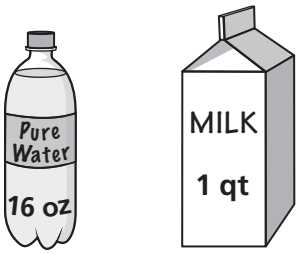

© Education Development Center, Inc.