Name _____ Date _____

Practice
Lesson 3

Adding Array Sections

Oh no! Juice spilled on the dot displays.
How many dots were there before the spill?

1. 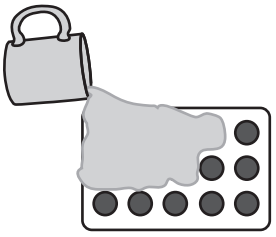

   ☐ dots

2. 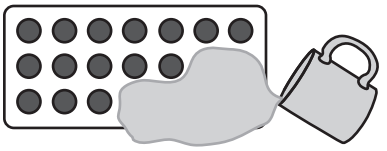

   ☐ dots

3. 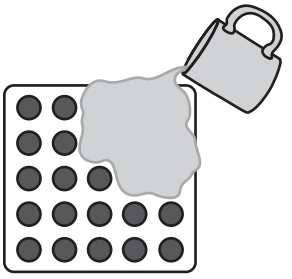

   ☐ dots

4. 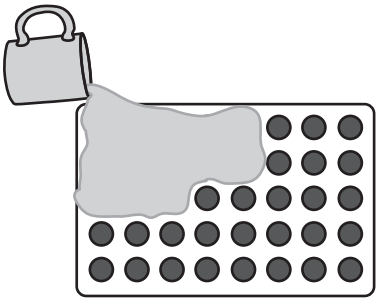

   ☐ dots

5. 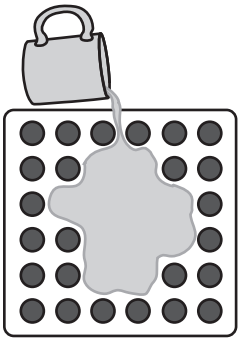

   ☐ dots

6. 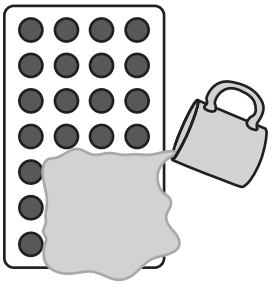

   ☐ dots

Test Prep

7. Maria has 12 coins that total 28¢. What coins does she have? Explain how you found your answer.

_____

_____

_____

© Education Development Center, Inc.