Name _____ Date _____

Spiral Review
Lesson 3

Algebra

Draw the next 3 figures in each pattern.

1. 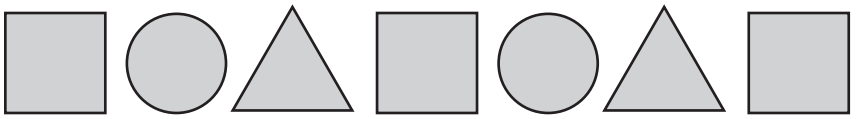

_____ _____ _____

2. 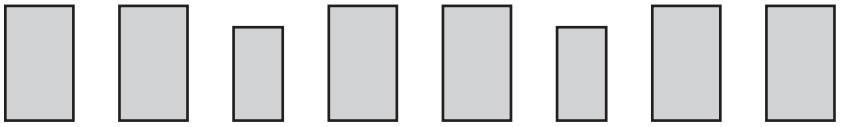

_____ _____ _____

3. 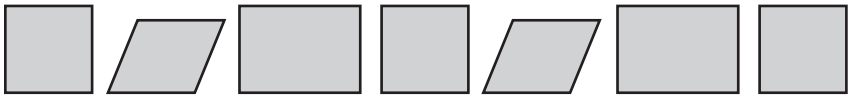

_____ _____ _____

4. 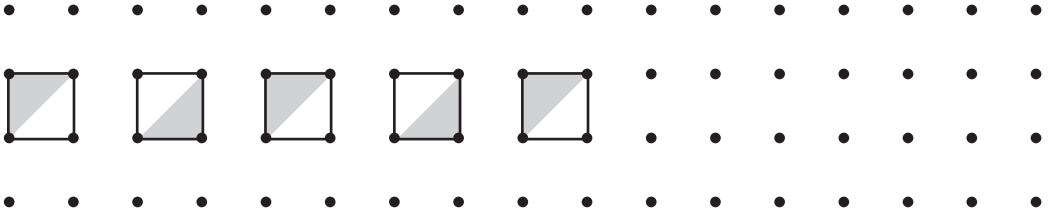

Number and Operations

Write a fraction for the shaded part of each figure.

5. 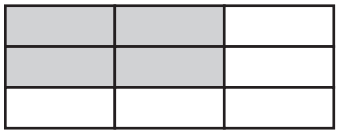

_____

6. 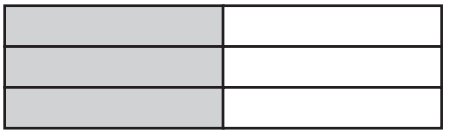

_____

7. 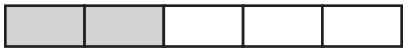

_____

8. 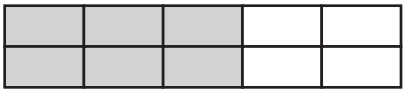

_____

9. 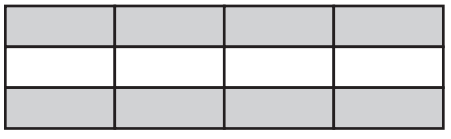

_____

10. 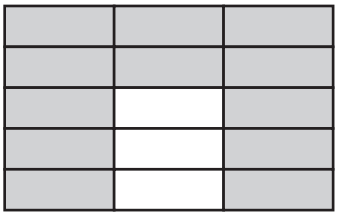

_____

© Education Development Center, Inc.