Name _____ Date _____

Spiral Review
Lesson 2

Number and Operations

Write a multiplication sentence for the array.

1

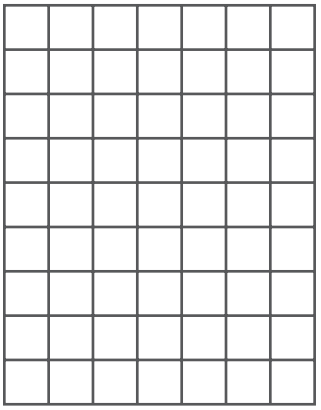

_____

2

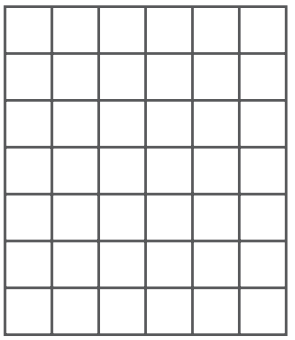

_____

Geometry

Find the perimeter and area of the figure. Then draw another figure on the grid that has the same perimeter but a different area.

3

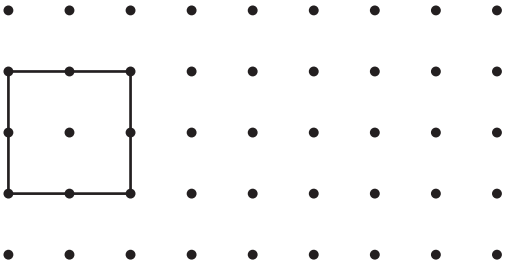

Perimeter = ☐ units

Area = ☐ square units

New Area = ☐ square units

4

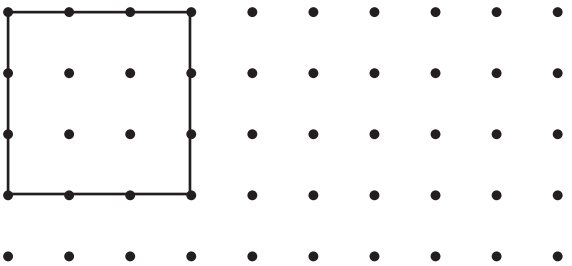

Perimeter = ☐ units

Area = ☐ square units

New Area = ☐ square units

© Education Development Center, Inc.