Name _____ Date _____

Spiral Review
Lesson 4

Algebra

Complete the card by writing Rule A and Rule B.

1

Front	Back	
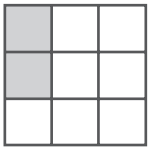	Rule A	Rule B

2

Front	Back	
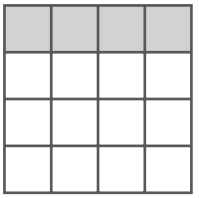	Rule A	Rule B

3

Front	Back	
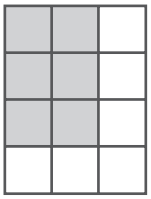	Rule A	Rule B

4

Front	Back	
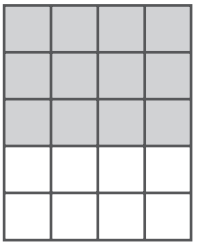	Rule A	Rule B

Geometry

Explain how a transformation can be used to demonstrate that the pair of figures is congruent.

5

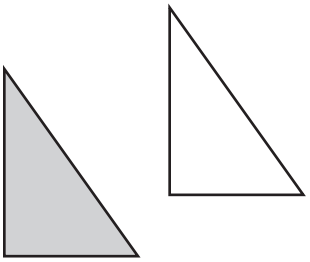

_____

_____

_____

6

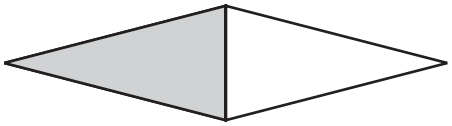

_____

_____

_____

© Education Development Center, Inc.