Name _____ Date _____

Spiral Review
Lesson 5

Number and Operations

Find the number of squares in each array.

1

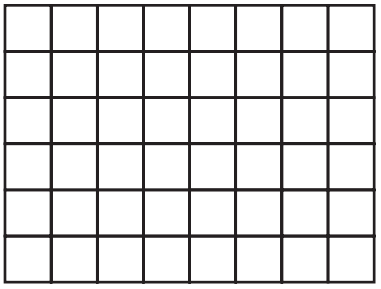

_____ squares

2

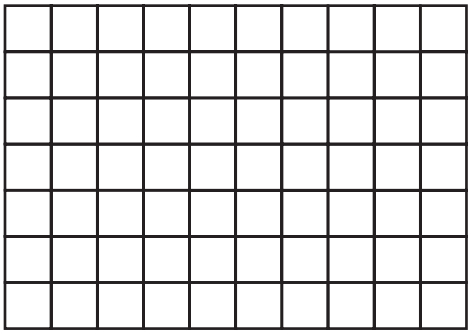

_____ squares

Geometry

Circle the quadrilateral that does not belong. Explain.

3

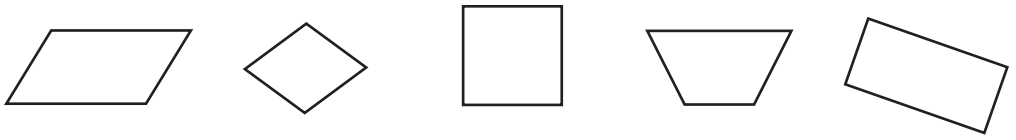

A B C D E

_____

Measurement

Write the number of cubes in each figure.

4

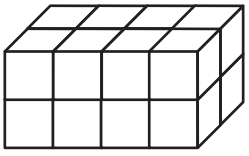

_____ cubes

5

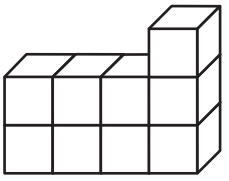

_____ cubes

© Education Development Center, Inc.