Name _____ Date _____

Extension
Lesson 5

Area of Triangles and Trapezoids

Follow the patterns.

Triangle 1

1

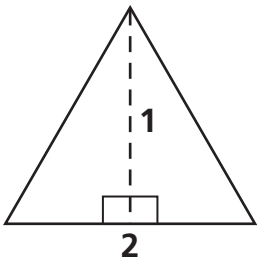

Area _____ sq units

Triangle 2

2

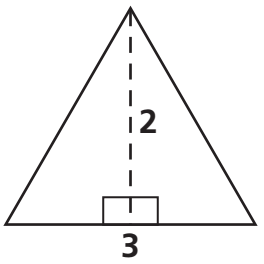

Area _____ sq units

Triangle 3

3

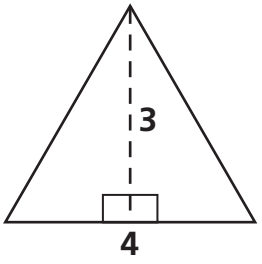

Area _____ sq units

Triangle 4

4

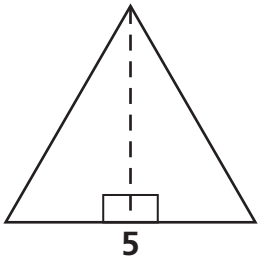

Area _____ sq units

Triangle 5

5

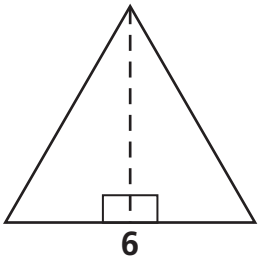

Area _____ sq units

Triangle 10

6

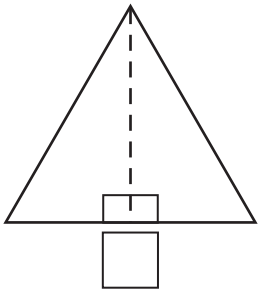

Area _____ sq units

Triangle 20

7

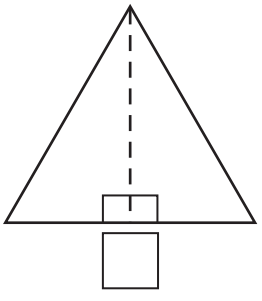

Area _____ sq units

Triangle ☐

8

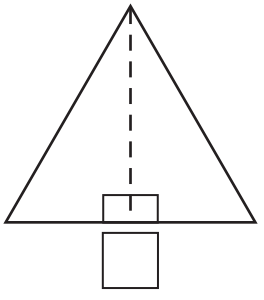

Area _____ sq units

© Education Development Center, Inc.